Juniper

JN0-648 Exam

Juniper Enterprise Routing and Switching Professional (JNCIP-ENT) Exam

Questions & Answers
Demo

Version: 7.0

Question: 1

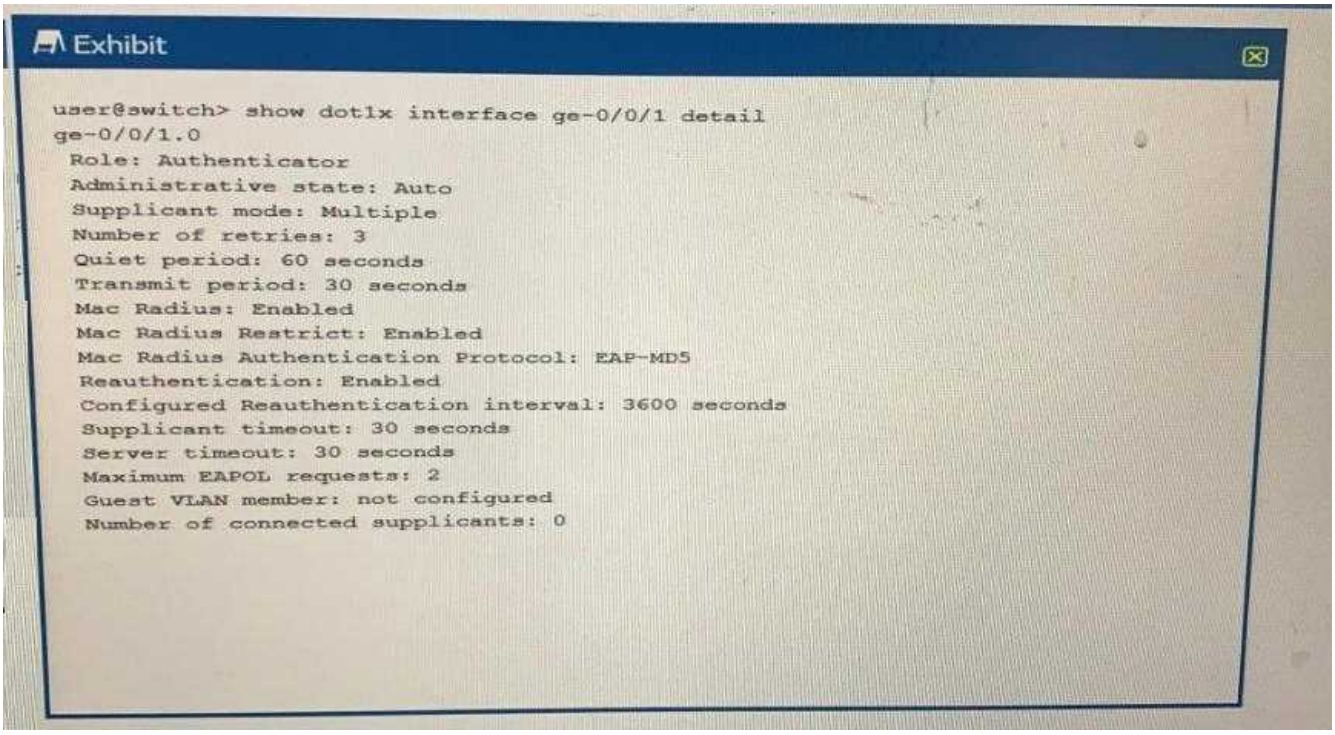

Exhibit:

```
user@switch> show dot1x interface ge-0/0/1 detail
ge-0/0/1.0
 Role: Authenticator
 Administrative state: Auto
 Supplicant mode: Multiple
 Number of retries: 3
 Quiet period: 60 seconds
 Transmit period: 30 seconds
 Mac Radius: Enabled
 Mac Radius Restrict: Enabled
 Mac Radius Authentication Protocol: EAP-MD5
 Reauthentication: Enabled
 Configured Reauthentication interval: 3600 seconds
 Supplicant timeout: 30 seconds
 Server timeout: 30 seconds
 Maximum EAPOL requests: 2
 Guest VLAN member: not configured
 Number of connected supplicants: 0
```

Which two statements are true about the 802. 1X output shown in the exhibit? (Choose two.)

A. EAPoL traffic will not be sent out of the use ge-0/0/1 interface
B. EAPoL traffic will be sent out of the ge-0/0/1 interface.
C. The supplicant is authenticated using 802. 1X
D. The supplicant is not authenticated using 802. 1X

Answer: BD

Question: 2

You receive the same 100.200.0/16 route from all four ISPs to which you are connected.
Referring to the exhibit, which ISP's route will be selected as active?

Exhibit

	AS-Path	MED	Local Preference	Origin
ISP-A	100 200 1	50	150	?
ISP-B	3000 1500	50	100	E
ISP-C	5000 4000	50	100	I
ISP-D	1000 7000	50	100	I

A. ISP-A
B. ISP-B
C. ISP-C
D. ISP-D

Answer: A

Question: 3

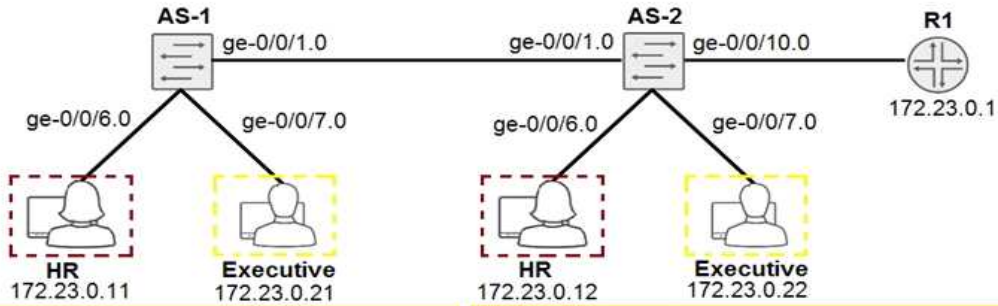

Click the Exhibit button.

```
[edit interfaces]
user@AS-1# show
ge-0/0/1 {
     unit 0 {
          family ethernet-switching {
               interface-mode trunk;
               vlan {
                    members-vlan-pri
               }
          }
     }
}
ge-0/0/6 {
     unit 0 {
          family ethernet-switching {
           interface-mode access;
           vlan {
                members hr;
                }
          }
     }
}
ge-0/0/7 {
   unit 0 {
        family ethernet-switching {
             interface-mode access;
             vlan {
                  members executive;
                }
           }
       }
  }
   [edit vlans]
   user@AS-1# show vlan
   vlan-pri {
        vlan-id 100;
        community-vlans [ executive hr ];
   }
   executive {
        vlan-id 20;
        private-vlan community;
   }
   hr {
        vlan-id 10;
        private-vlan community;
   }
```

```
[edit interfaces]
user@AS-2# show
ge-0/0/1 {
     unit 0 {
          family ethernet-switching {
               interface-mode trunk;
               vlan {
                    members-vlan-pri
               }
          }
     }
}
ge-0/0/6 {
     unit 0 {
          family ethernet-switching {
           interface-mode access;
           vlan {
                members hr;
                }
          }
     }
}
ge-0/0/7 {
   unit 0 {
     family ethernet-switching {
          interface-mode access;
          vlan      {
                    members executive;
                    }
                }
            }
          }
          ge-0/0/10 {
             unit 0 {
               family ethernet-switching {
                    interface-mode turnk;
                    vlan {
                         members vlan-pri;
                    }
                }
            }
          }

          [edit vlans]
          user@AS-2# show vlan
          vlan-pri {
               vlan-id 100;
               community-vlans [ executive hr ];
      }
      executive {
           vlan-id 20;
           private-vlan community;
      }
      hr {
           vlan-id 10;
           private-vlan community;
      }
```

You recently implemented the configuration shown in the exhibit. After committing these changes, the community devices connected to AS-1 are not able to communicate with the appropriate community devices connected to AS-2.

What must be done to allow these community devices to communicate?

A. You must configure to allow the ge-0/0/1 interface on AS-1 as the inter-switch.
B. You must configure the ge-0/0/10 interface on AS-1 as the inter-switch link.
C. You must configure the ge-0/0/1 interface on both switches the inter-switch links.
D. You must configure an isolation VLAN ID under the vlan-pri vlan on the AS-2 switch.
D. You must configure an isolation VLAN ID under the vlan-pri VLAN on both switches.

Answer: C

Question: 4

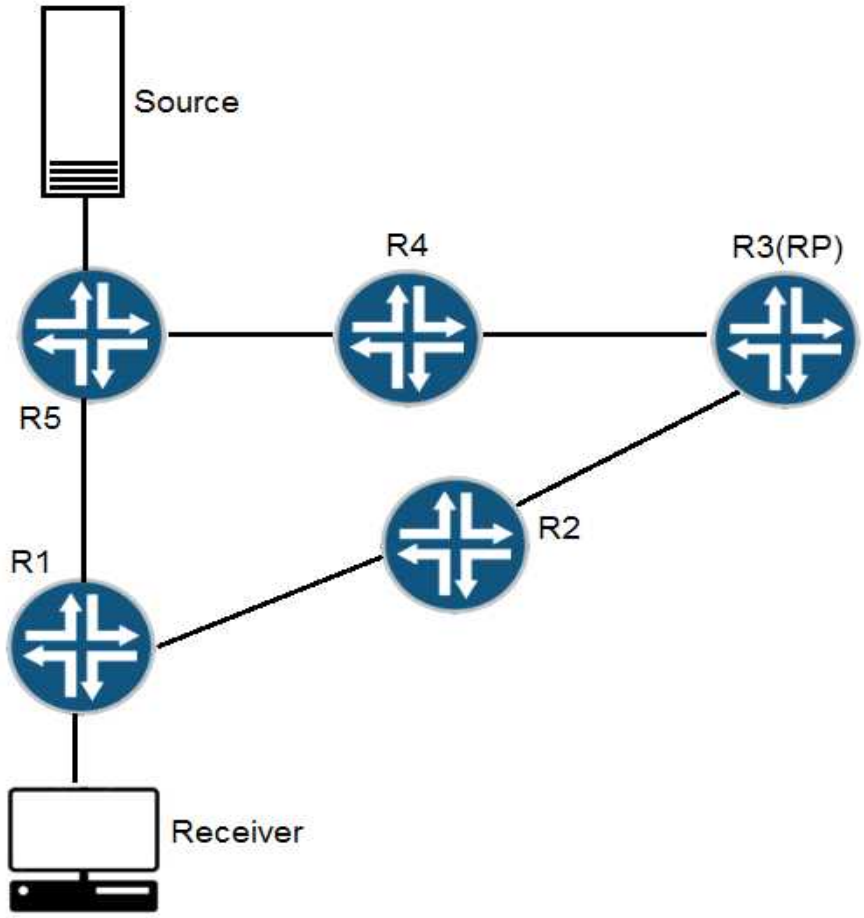

Exhibit:

Referring to the exhibit, a RMSM network is set up to enable communication between multicast devices. Which statement is true in this scenario?

A. After the formation of the shortest-path tree, a join message is sent from R2 to R1.
B. After the formation of the shortest-path tree, a join message is sent from R1 to R5
C. After the formation of the shortest-path tree, a prune message is sent from R1 to R2.
D. After the formation of the shortest-path free, a prune message is sent from R1 to R5.

Answer: C

Question: 5

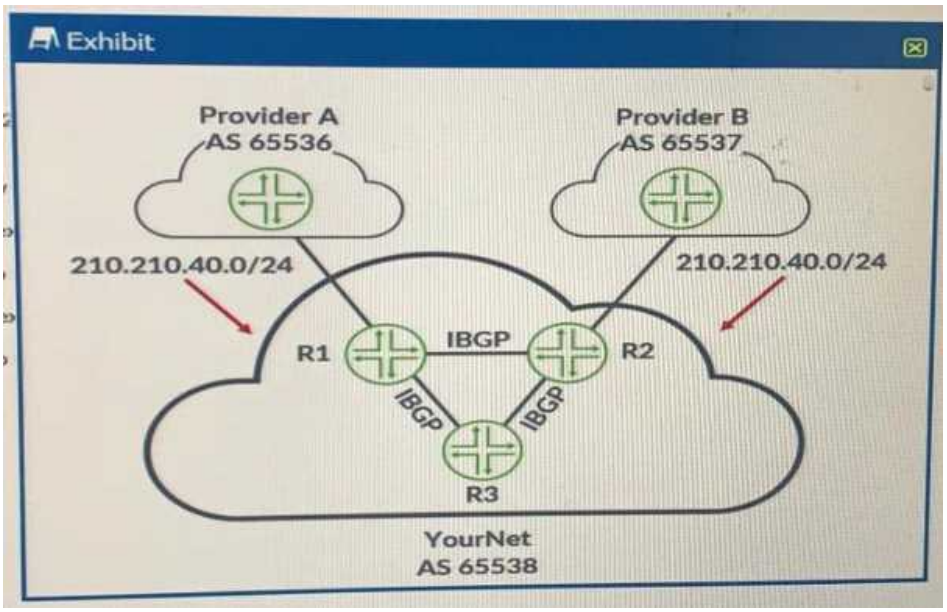

Exhibit:

YourNet is learning the 210.210.40.0/24 route from Provider A and Provider B YourNet would like to forward traffic destined to the 210.210.40.0/24 networking using Provider B.
Referring to the exhibit, how would you accomplish this task?

A. Add the well-known no-export community to the routes learned through R2.
B. Apply an export policy to R1's IBGP peers to set a higher local preference.
C. Add the well-known no-export community to the routes learned through R1.
D. Apply an export policy to R2's IBGP peers to set a Their local preference.

Answer: D